Welche der folgenden Gleichungen ist richtig:

1. $K_2CO_3 + C \rightarrow K + CO$
2. $K_2CO_3 + 2C \rightarrow 2K + 3CO$
3. $K_2CO_3 + C \rightarrow 2K + CO$
4. $K_2CO_3 + 2C \rightarrow 2K + 2CO$

1. $3Na + 3NH_3 \rightarrow 3NaNH_2 + H_2$
2. $2Na + NH_3 \rightarrow 2NaNH_2 + H_2$
3. $3Na + 3NH_3 \rightarrow 4NaNH_2 + H_2$
4. $2Na + 2NH_3 \rightarrow 2NaNH_2 + H_2$

1. $2HNO_3 + 2K_2CO_3 \rightarrow 2KNO_3 + H_2O + CO_2$
2. $3HNO_3 + 2K_2CO_3 \rightarrow 3KNO_3 + H_2O + CO_2$
3. $2HNO_3 + K_2CO_3 \rightarrow 2KNO_3 + H_2O + CO_2$
4. $3HNO_3 + 3K_2CO_3 \rightarrow 3KNO_3 + 3H_2O + 3CO_2$

1. $H_2SO_4 + 2NaOH \rightarrow Na_2SO_4 + 2H_2O$
2. $H_2SO_4 + 2NaOH \rightarrow Na_2SO_4 + H_2O$
3. $3H_2SO_4 + 2NaOH \rightarrow Na_2SO_4 + 3H_2O$
4. $3H_2SO_4 + NaOH \rightarrow Na_2SO_4 + H_2O$

© Brigitte Koliander und Erich Faissner

Lösungen:

Block 1 Gleichung 2

Block 2 Gleichung 4

Block 3 Gleichung 3

Block 4 Gleichung 1

© Brigitte Koliander und Erich Faissner